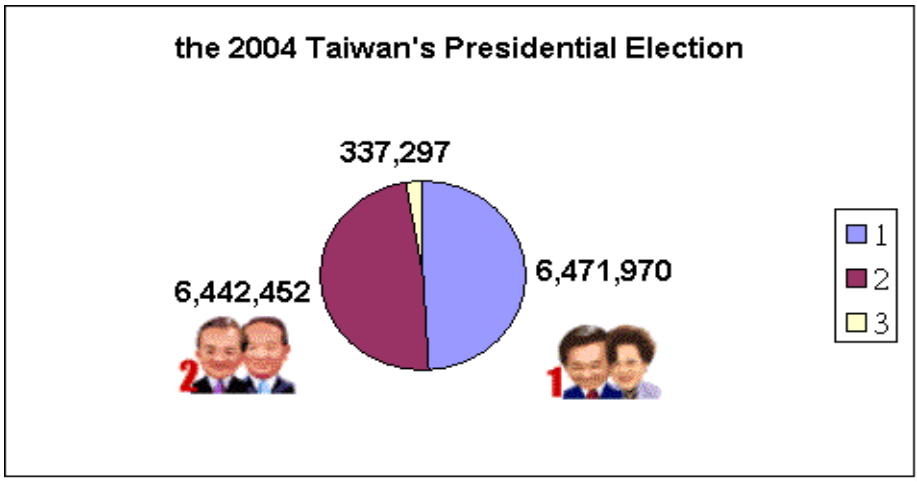

A. This is the voting data about the 2004 Presidential Election in Taiwan. Answer question 46~47 according to the data.

eligible voters	total cast	votes for No 1.	votes for No 2.	invalid votes
16,507,179	13,251,719	6,471,970	6,442,452	337,297

vote 投票
invalid votes 廢票

Resource: ***Taipei News***

46. How many people attended the voting?
(A) 6,471,970 (B) 6,442,452 (C) 337,297 (D) 13,251,719

47. Who won the election?
(A) No 1. (B) No. 2

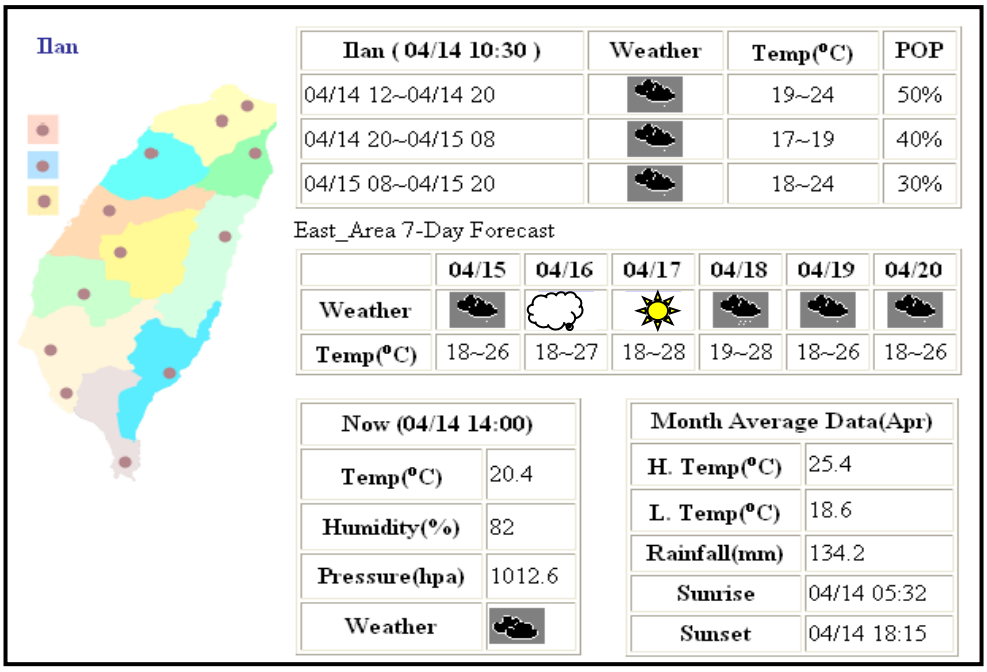

B. Jenny will have holidays next week. During the holidays, she plans to visit the north coast and stay for a night.

Ilan

Ilan (04/14 10:30)	Weather	Temp(°C)	POP
04/14 12~04/14 20		19~24	50%
04/14 20~04/15 08		17~19	40%
04/15 08~04/15 20		18~24	30%

East_Area 7-Day Forecast

	04/15	04/16	04/17	04/18	04/19	04/20
Weather						
Temp(°C)	18~26	18~27	18~28	19~28	18~26	18~26

Now (04/14 14:00)	
Temp(°C)	20.4
Humidity(%)	82
Pressure(hpa)	1012.6
Weather	

Month Average Data(Apr)	
H. Temp(°C)	25.4
L. Temp(°C)	18.6
Rainfall(mm)	134.2
Sunrise	04/14 05:32
Sunset	04/14 18:15

This webpage is adapted from ***Central Weather Bureau***

48. Which days are fine for her to go?

(A) April 15 and 16. (B) April 16 and 17. (C) April 17 and 18. (D) April 18 and 19.

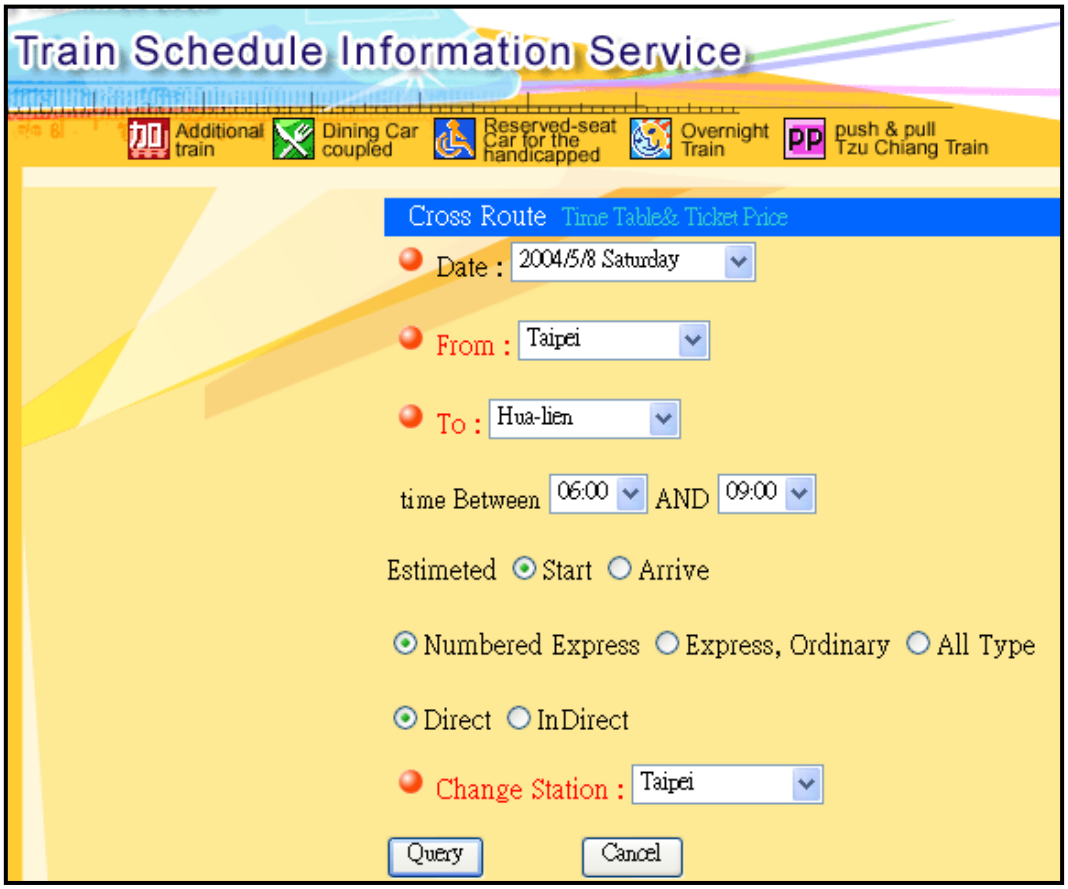

C. Lucy has to travel on business. Her boss told her to save money as possible. She is ordering the train ticket on net.

This webpage and the schedule are adapted from ***Taiwan Railway Administration***

49. Where will she go?

(A) Taipei (B) Kaohsiung (C) Hualien (D) Taitung-hsin

50. Here are various train schedule for her to take as following:

Number	Starting Station		Destination Station	Departure Time	Arrival Time	Fare (NT$)
1051	Shu-lin	to	Taitung-hsin	06:45	09:37	445
51	Chung-li	to	Taitung-hsin	07:53	11:45	343
42	Taichung	to	Taitung-hsin	09:45	13:36	343
2033	Shu-lin	to	Hua-lien	10:30	13:46	445
1055	Shu-lin	to	Kaohsiung	13:16	16:15	445

Which train number will she take?

(A) 1051 (B) 2033 (C) 42 (D) 51

Ans: 46. **D** 47. **A** 48. **B** 49. **C** 50. **D**